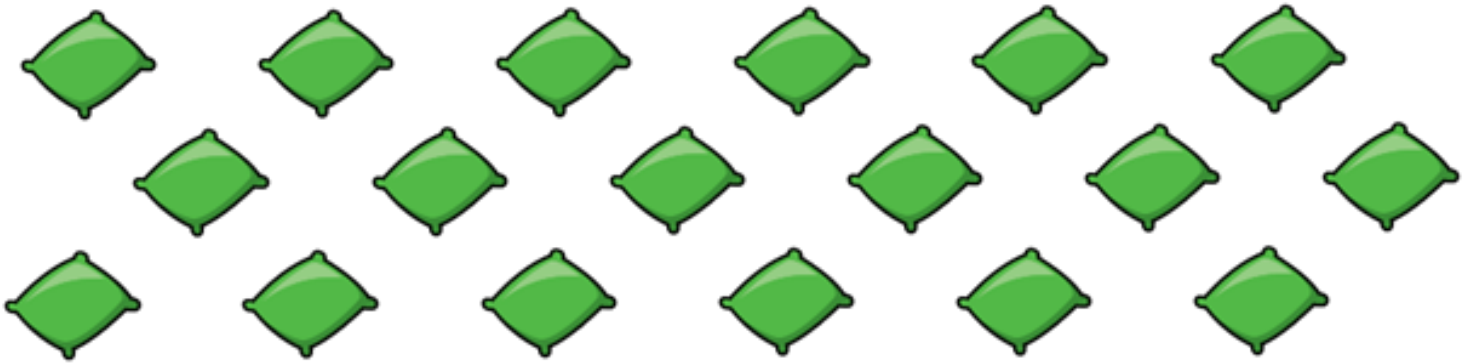

How many beanbags are there?

There are ____ beanbags.

Complete the missing numbers.

44	45	46	47		

26	27	28			

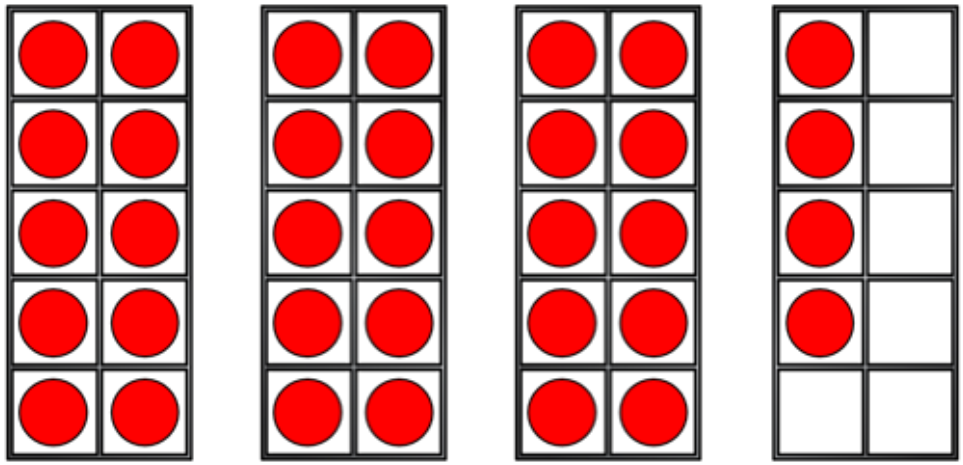

How many counters are there?

There are _____ counters.

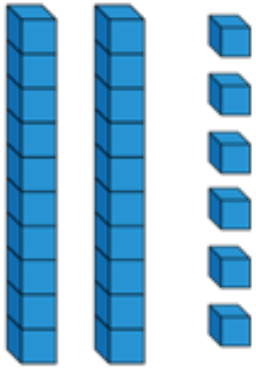

Amy makes a number.

What number has Amy made?

Amy has made the number ____

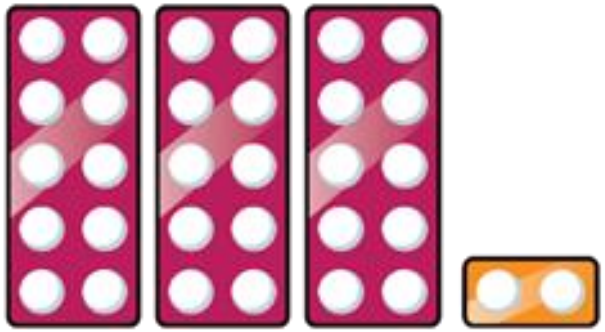

Sam makes a number.

What number has Sam made?

Sam has made the number ____

Circle 35

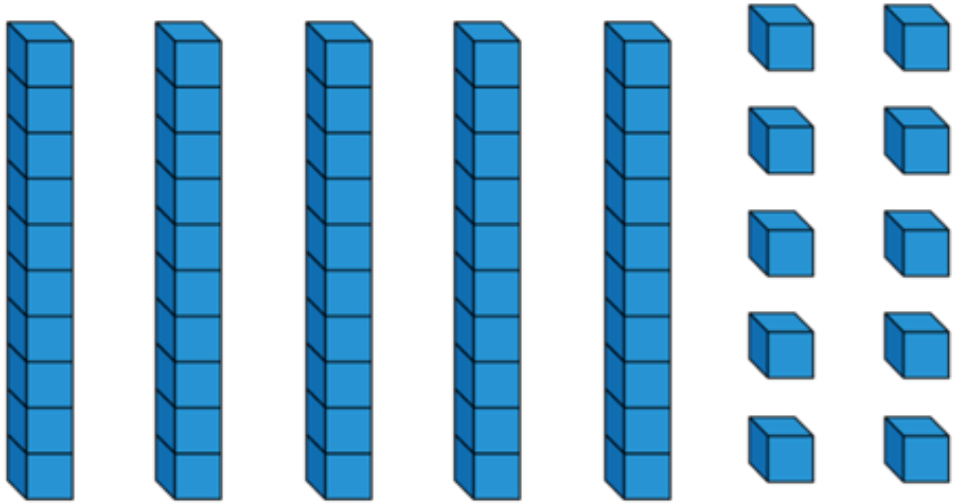

Complete the sentences.

1 more than 38 is ☐

1 less than 30 is ☐

24 is 1 less than ☐

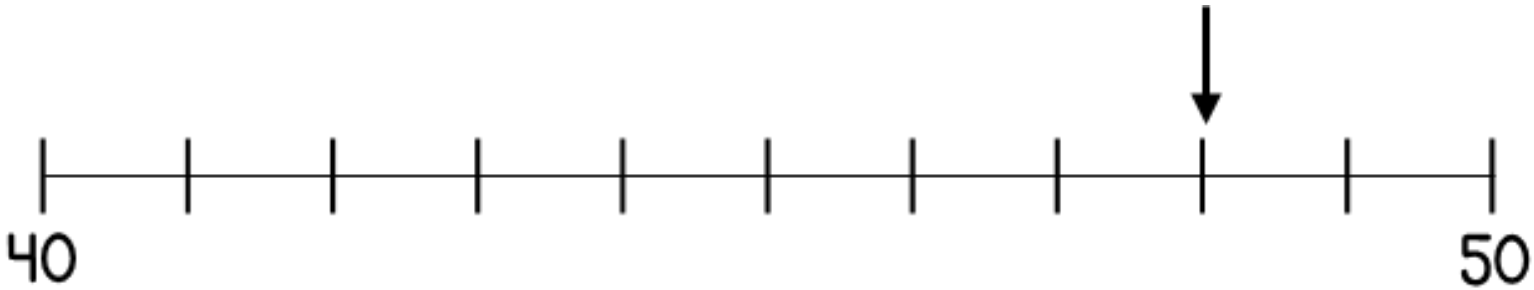

Here is a number line.

What number is the arrow pointing to?

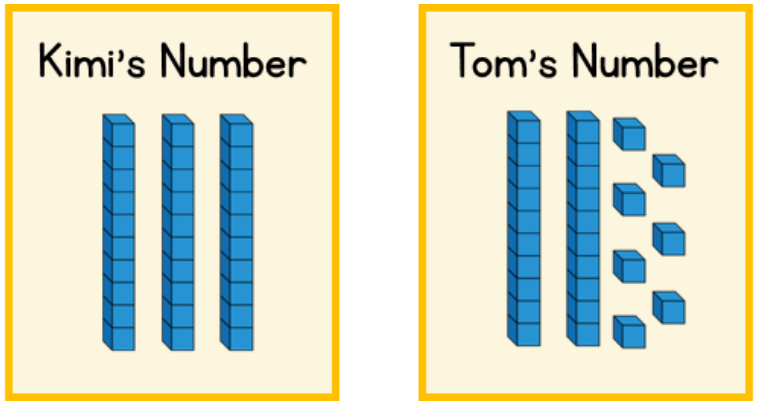

Kimi and Tom have each made a number.

Who has made the smallest number?

Circle your answer.

Kimi Tom They have made the same number.

Circle the largest number.

35 38 29

Tick the tallest tower

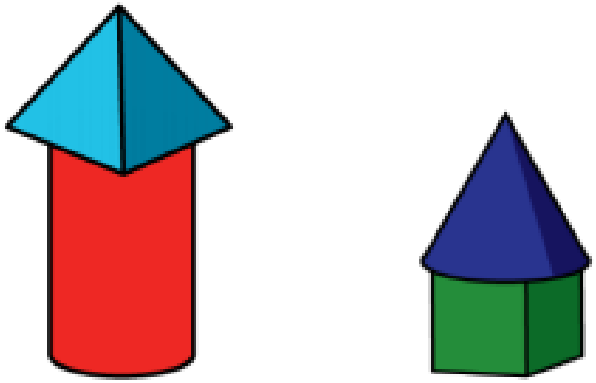

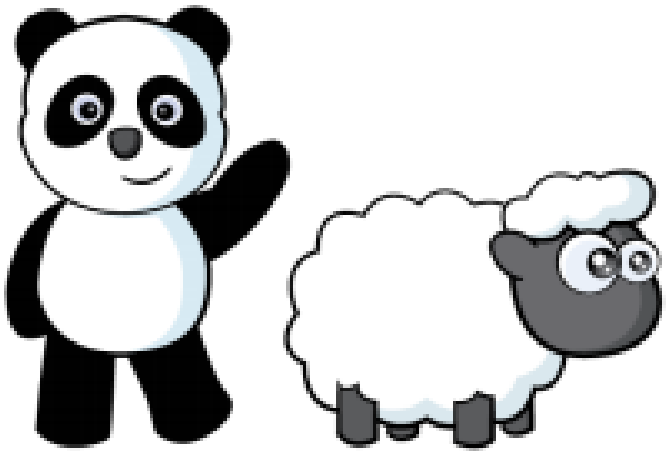

Complete the sentence using the word

taller or **shorter**

The sheep is _____ than the panda.

Circle the longest pencil.

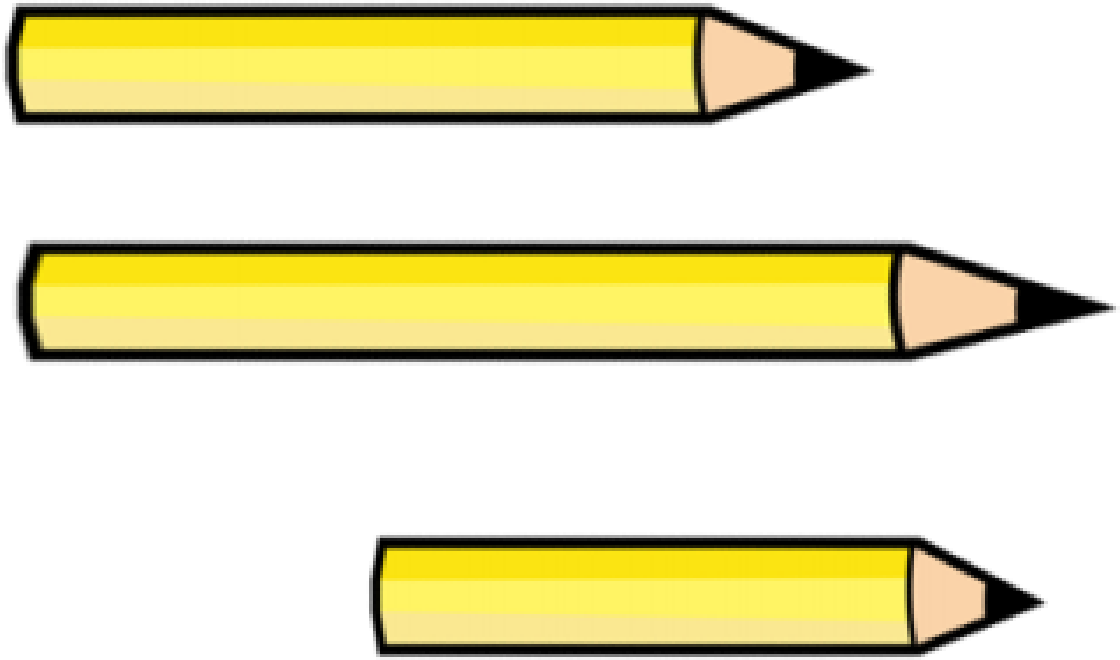

Dexter is measuring using squares.

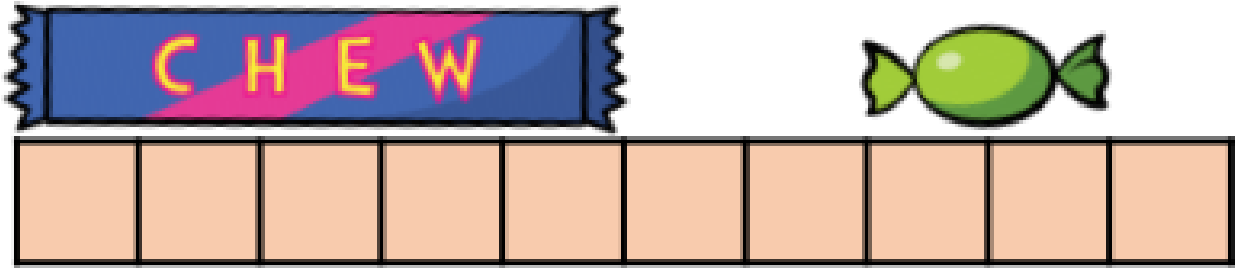

How many squares long is the 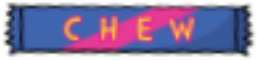

? ____ squares

How many squares long is the 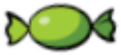 ? ____ squares

How much longer is the 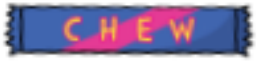

____ squares

than the 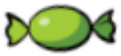 ?

Draw a shorter tree.

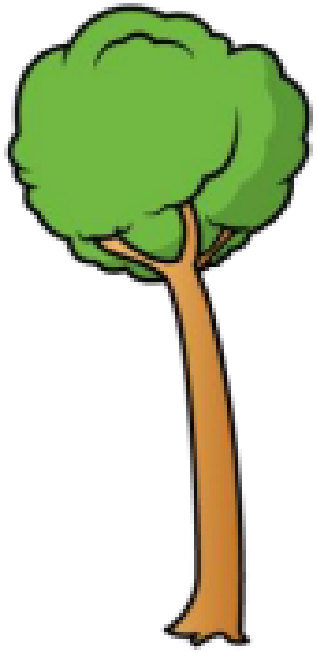

Tick the correct sentences.

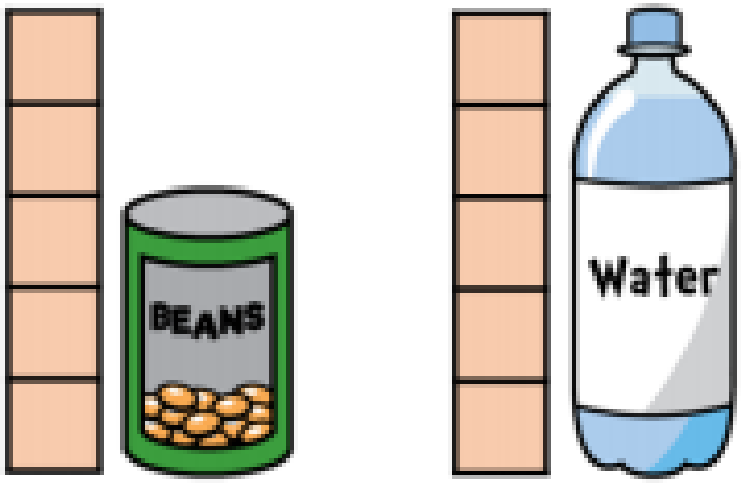

The 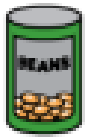 is 5 squares tall.

The 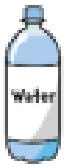 is 5 squares tall.

The 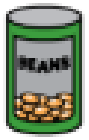 is 2 squares shorter than the 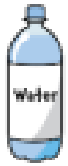

Ron measures some objects.

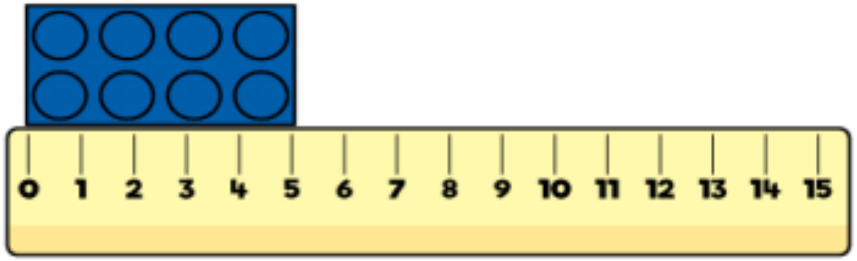

The 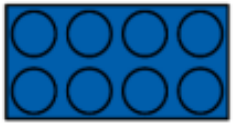 is ☐ cm long.

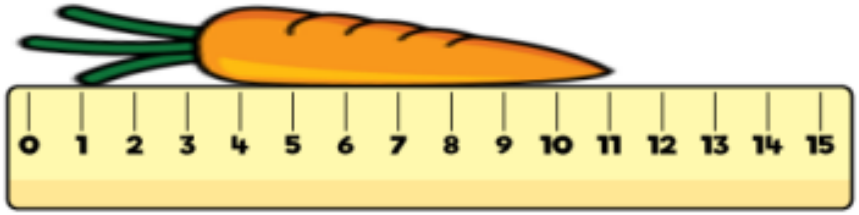

The 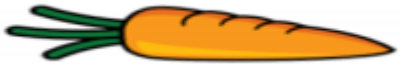 is ☐ cm long.

True or False ?

The 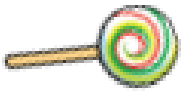 is 7cm long ?

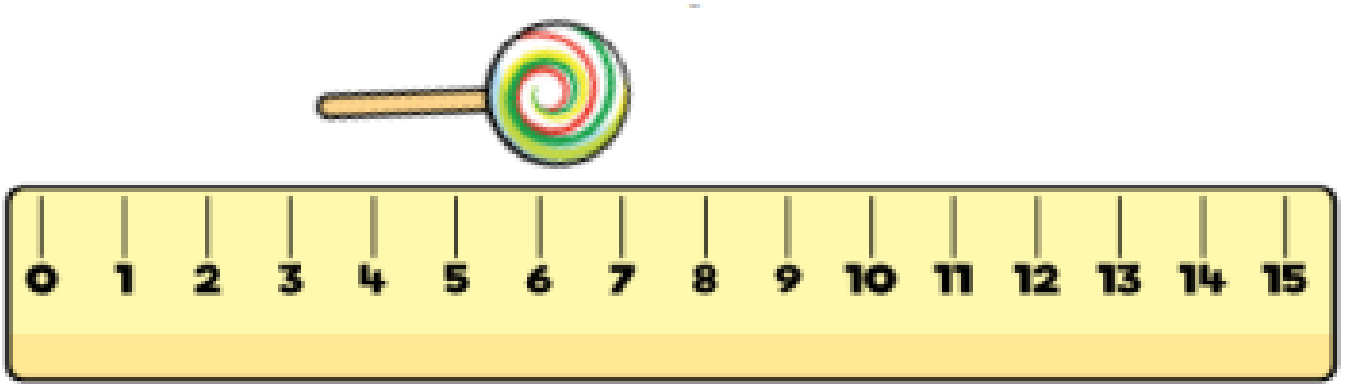

True

False

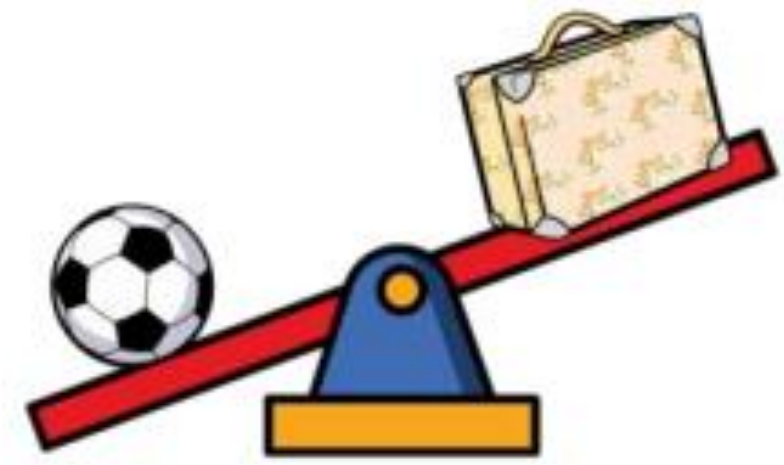

Complete the sentences.

The ball is _____ than the suitcase.

Circle the correct word

heavier lighter

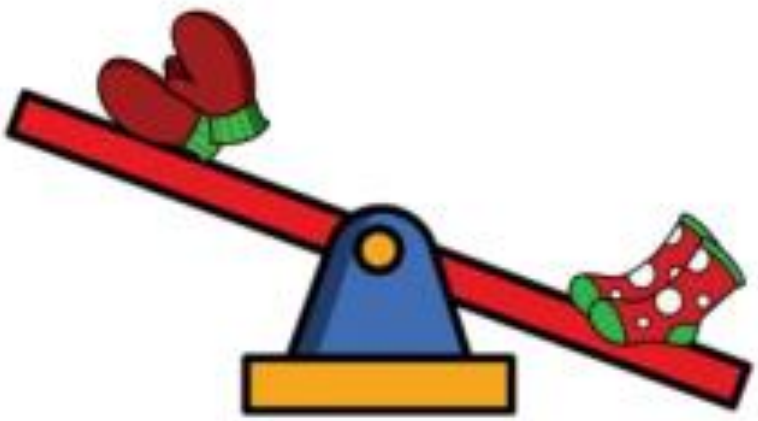

Complete the sentences.

The gloves are _____ than the socks.

Circle the correct word

heavier lighter

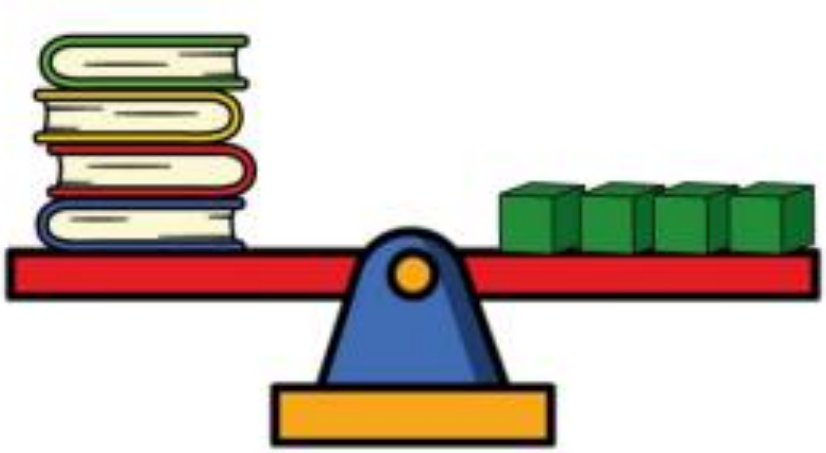

Mo is weighing books.

Tick the correct sentences.

4 books weigh the same as 4 blocks. ☐

4 books weigh more than 4 blocks. ☐

3 books weigh the same as 4 blocks. ☐

Colour the glasses to make the statements correct.

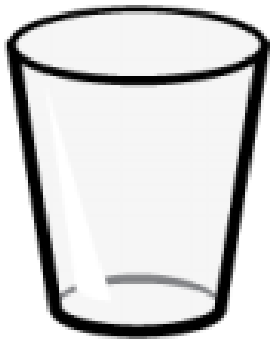

The glass is almost full.

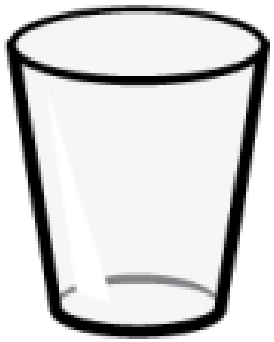

The glass is full.

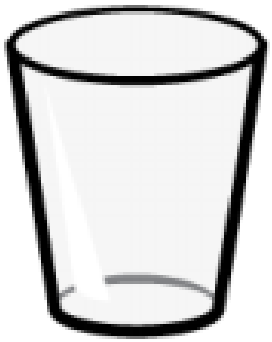

The glass is empty.

Alex is weighing beanbags.

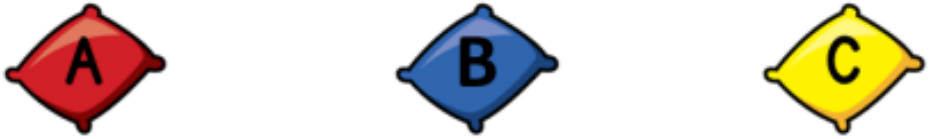

Beanbag A Beanbag B Beanbag C

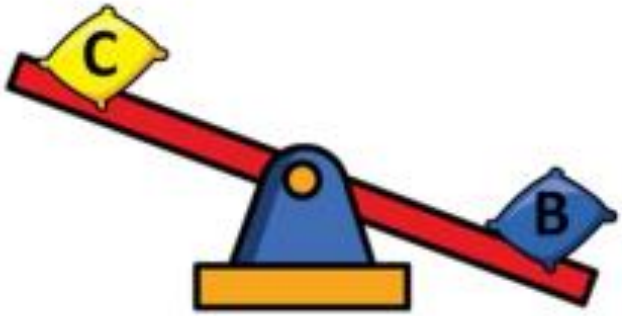

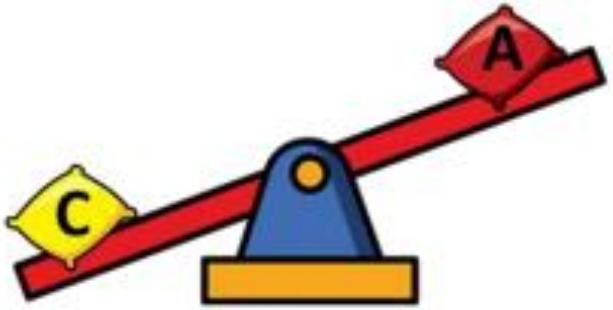

Place the beanbags in order from lightest to heaviest.

_____ _____ _____

Lightest Heaviest

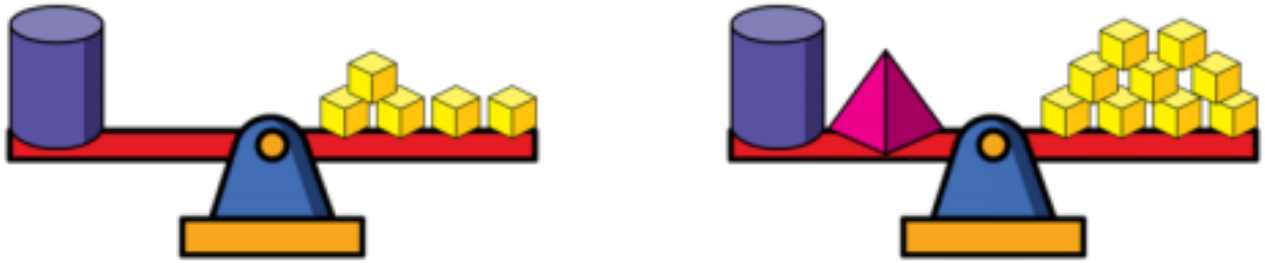

What is the mass of the pyramid?

____ Cubes

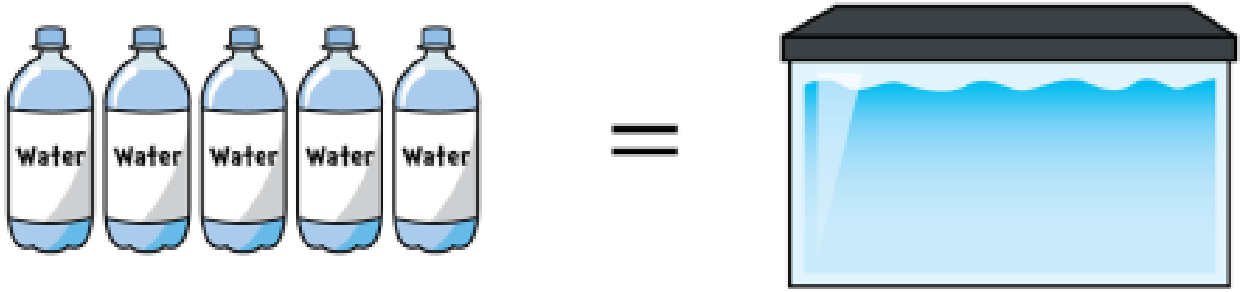

It takes 5 bottles of water to fill 1 fish tank.

How many 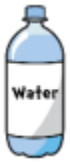 will it take to fill 2 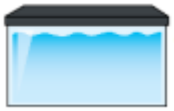 ? _____

How many 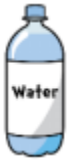 will it take to fill 3 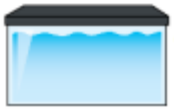 ? _____

How many 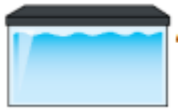 can be filled with 20 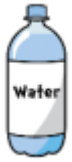 ? _____

Which groups are equal?

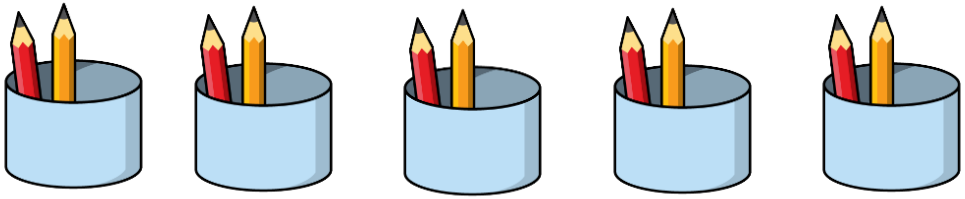

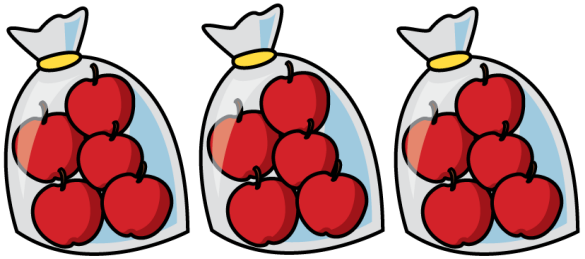

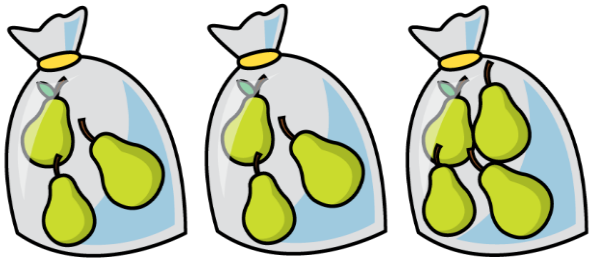

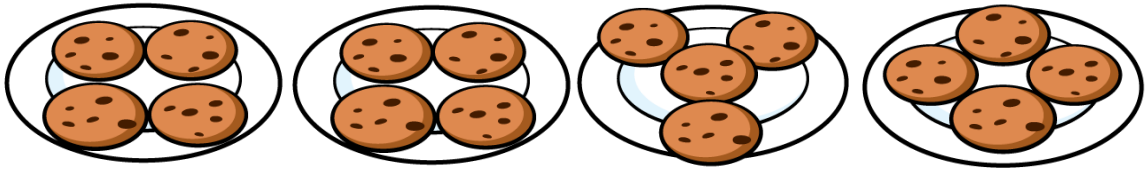

How many counters altogether?

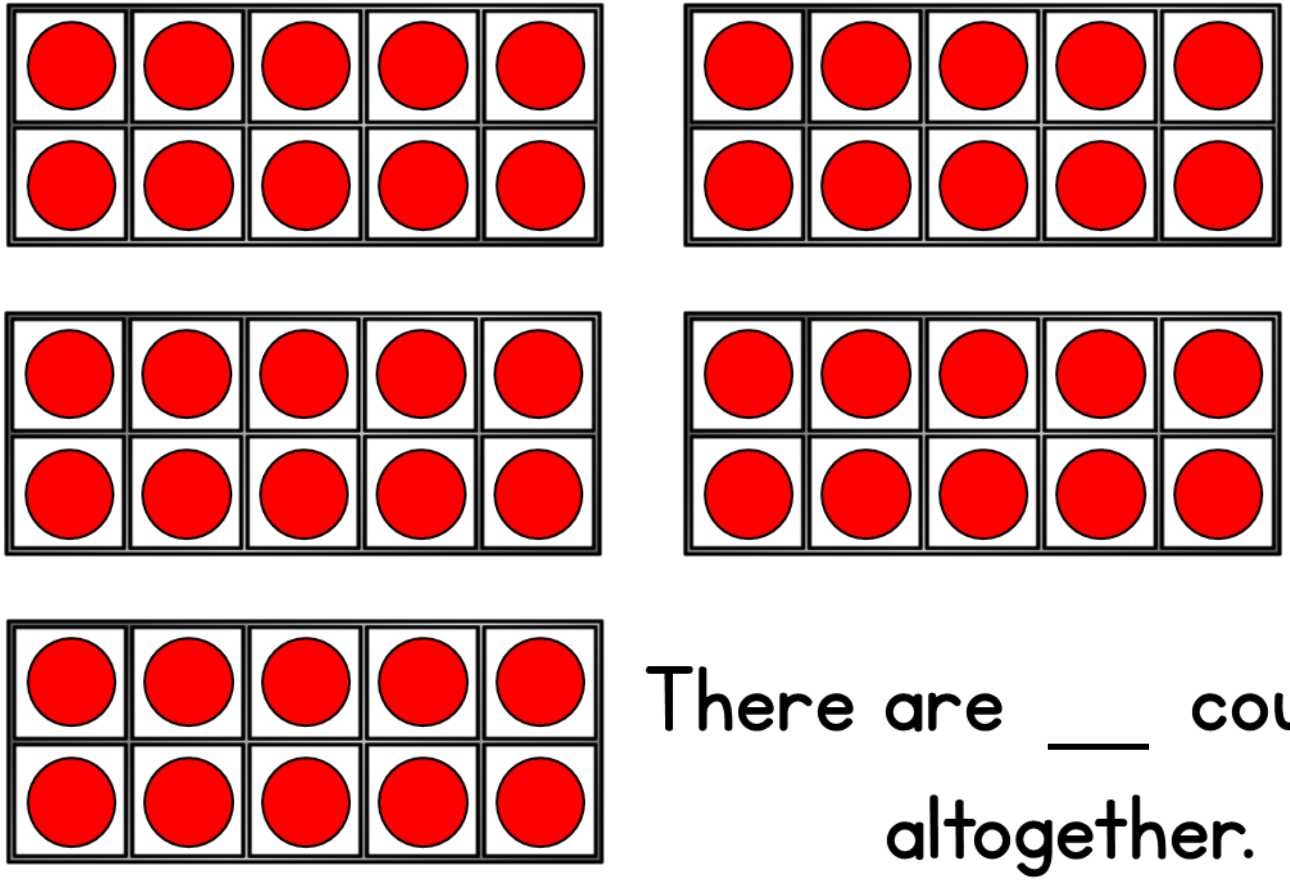

There are ___ counters altogether.

Tom has 8 bread rolls.

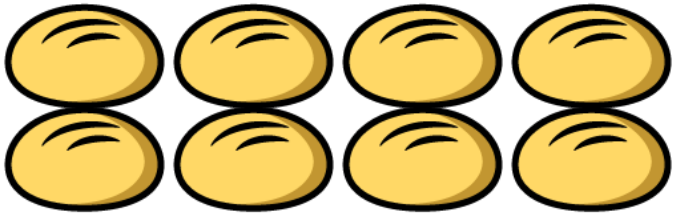

He shares them equally between two plates.

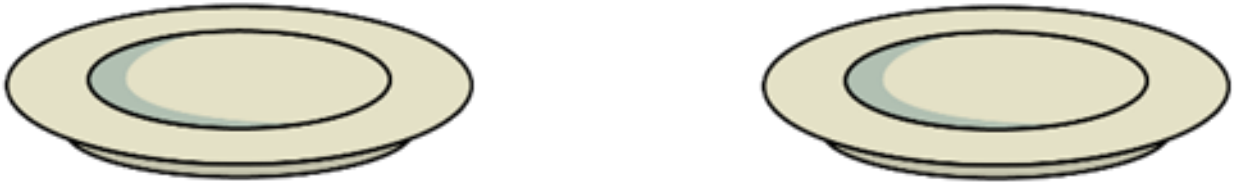

How many bread rolls are there on each plate?

There are ___ bread rolls on each plate.

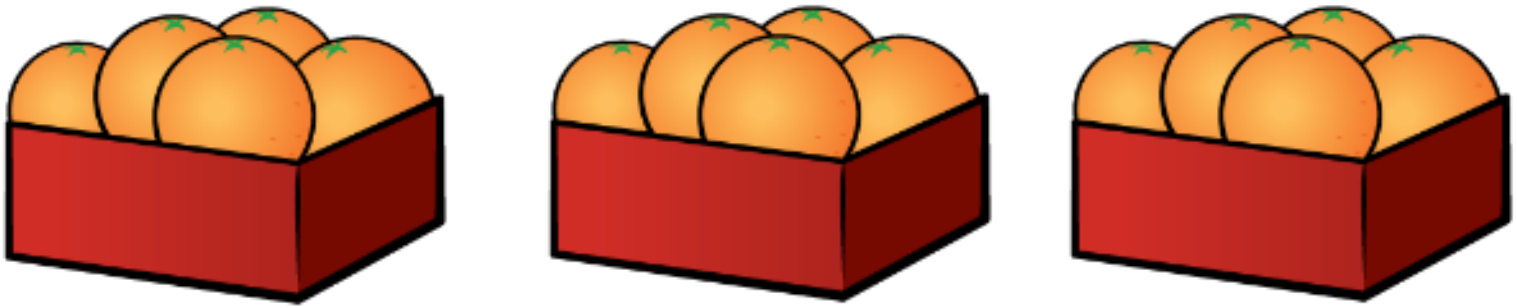

Complete the sentences.

There are ___ oranges in each box.

There are ___ boxes of ___ oranges.

There are ___ oranges altogether.

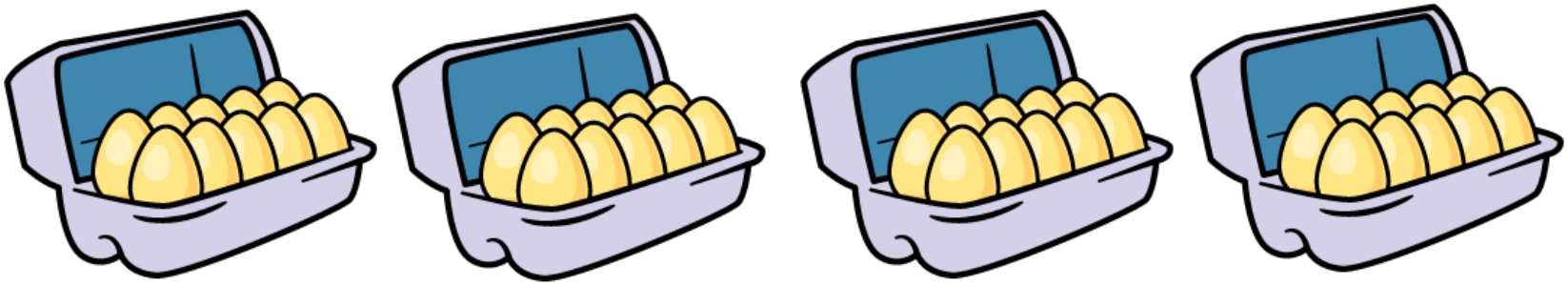

How many eggs altogether?

There are ___ eggs in each box.

There are ___ boxes of ___ eggs.

___ + ___ + ___ + ___ = ____

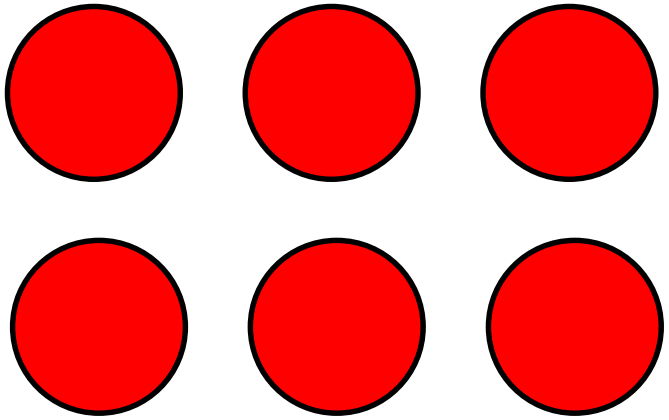

Eva makes an array with counters.

Fill in the numbers to describe the array.

___ + ___ = ____

___ + ___ + ___ = ____

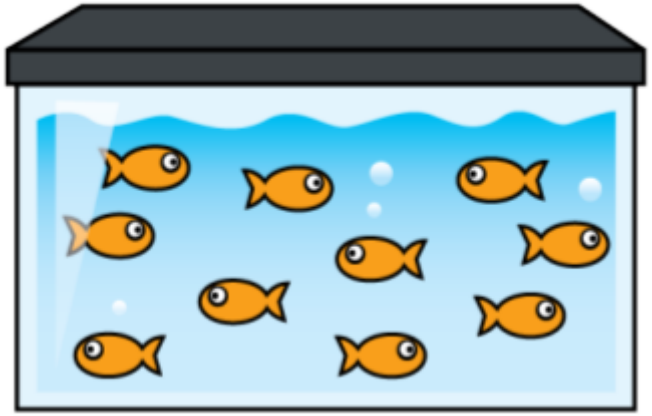

Beth has 10 fish in a tank.

She puts them into some bowls.

There are the same number of fish in each bowl.

How many bowls could she use?

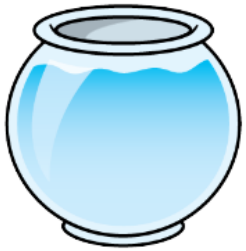

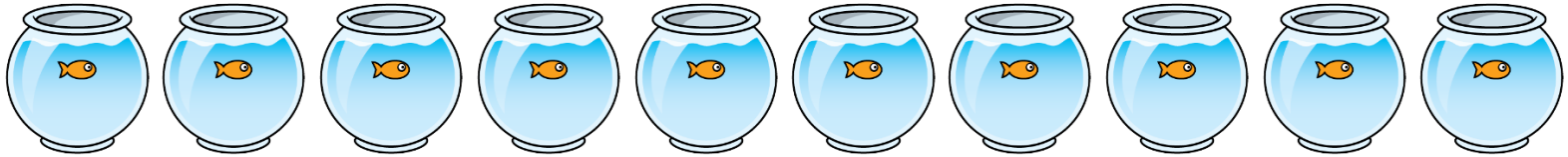

___ bowls with ___ fish in each bowl.

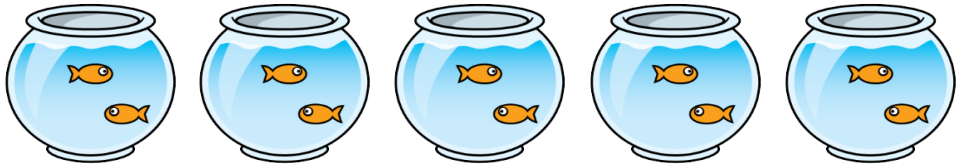

___ bowls with ___ fish in each bowl.

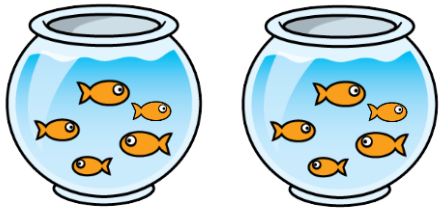

___ bowls with ___ fish in each bowl.

Year 1 - End of Block

Time

#MathsEveryoneCan

Match the times to the clocks.

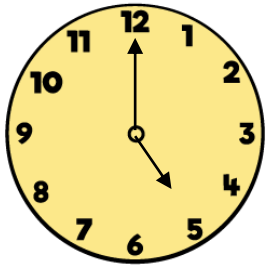

five o'clock

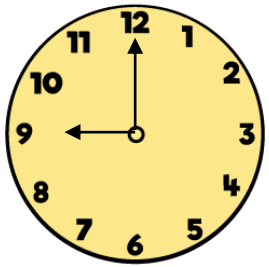

six o'clock

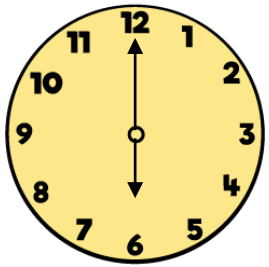

nine o'clock

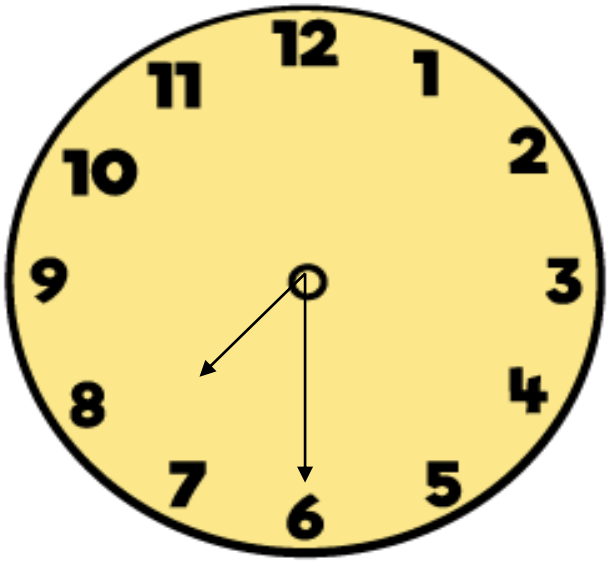

Circle the time shown on the clock.

seven o'clock	half past seven	half past six

Sort the activities into the groups.

morning

evening

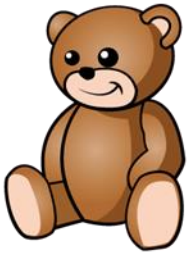

bedtime

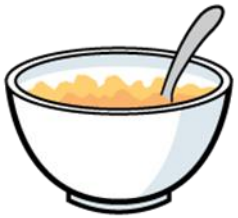

breakfast

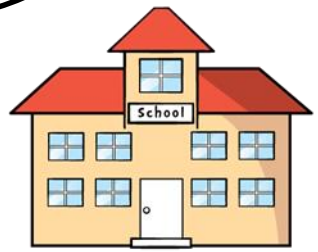

go to school

Complete the missing days of the week.

Friday

Saturday

Sunday

_____

Tuesday

_____

Thursday

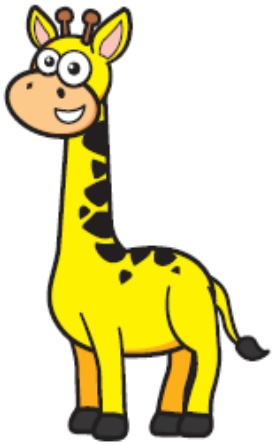

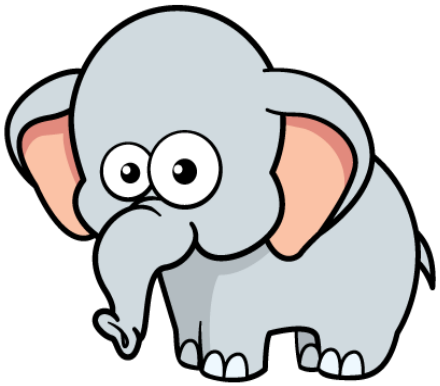

Today is Wednesday.

Sam is going to the zoo tomorrow.

What day is Sam going to the zoo?

Sam is going to the zoo on _____

Complete the sentences.

Use the words to help you.

My favourite film is about two _____ long.

I can write my name in three _____.

My favourite song is about 3 _____ long.

minutes seconds hours

Here are the times 3 children spent reading last week.

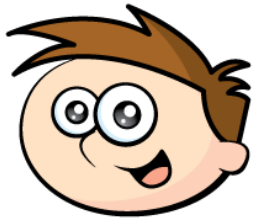

Teddy

45 minutes

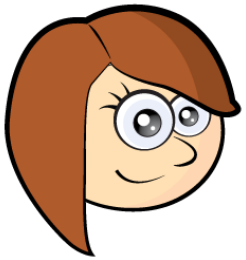

Rosie

2 hours

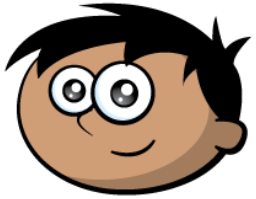

Amir

54 minutes

Who read for the longest?